K.G(Maths)

C.A.E.H.S(Primary sec),2020

Write the between numbers(maths copy)

a) 9 _____ 11

b) 16 _____ 18

c) 29 _____ 31

d) 39_____41

e) 46 _____48

f) 50 _____ 52

g) 54_____56

h) 59_____61

i) 74 _____76

j) 79_____ 81

k) 89_____ 91

l) 98_____100

Shapes

Draw and colour the following shapes(maths copy)

1)

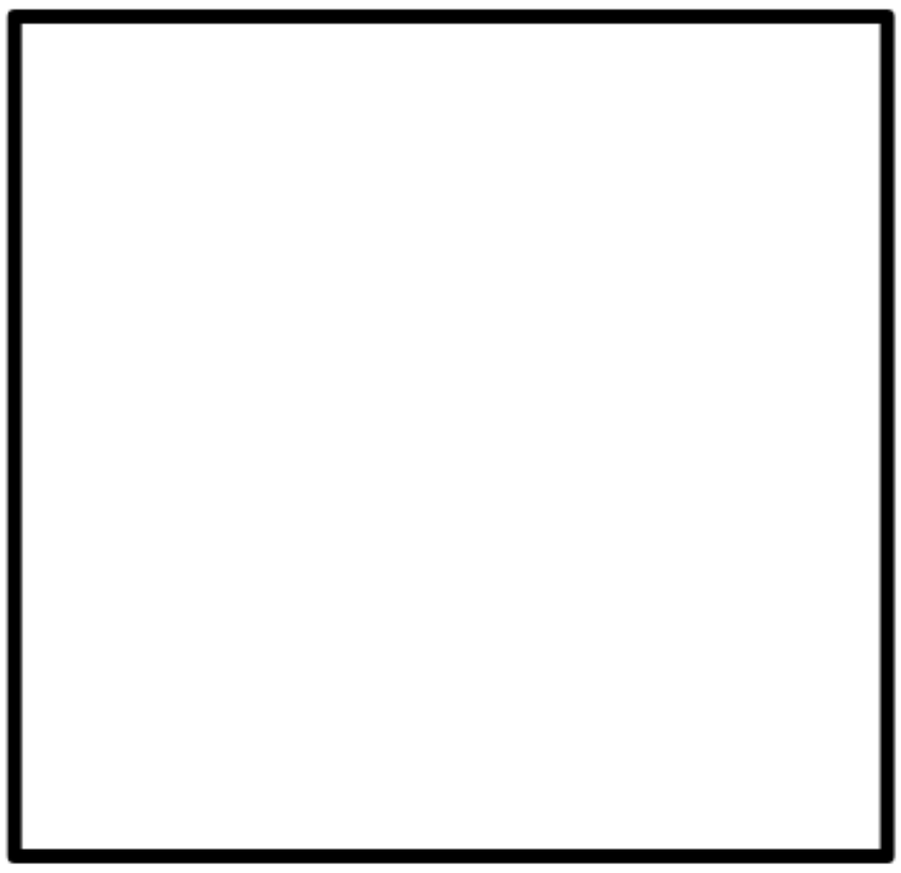

SQUARE

---

2)

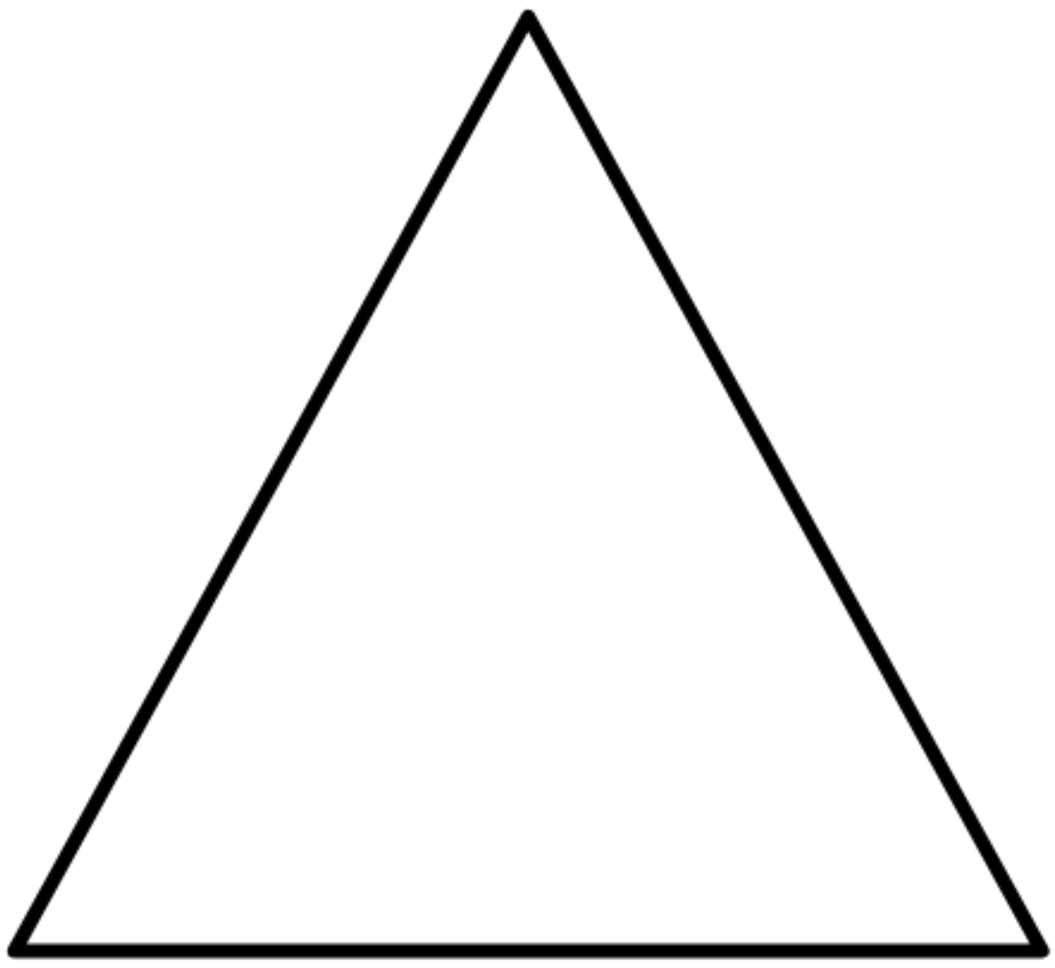

TRIANGLE

---

3)

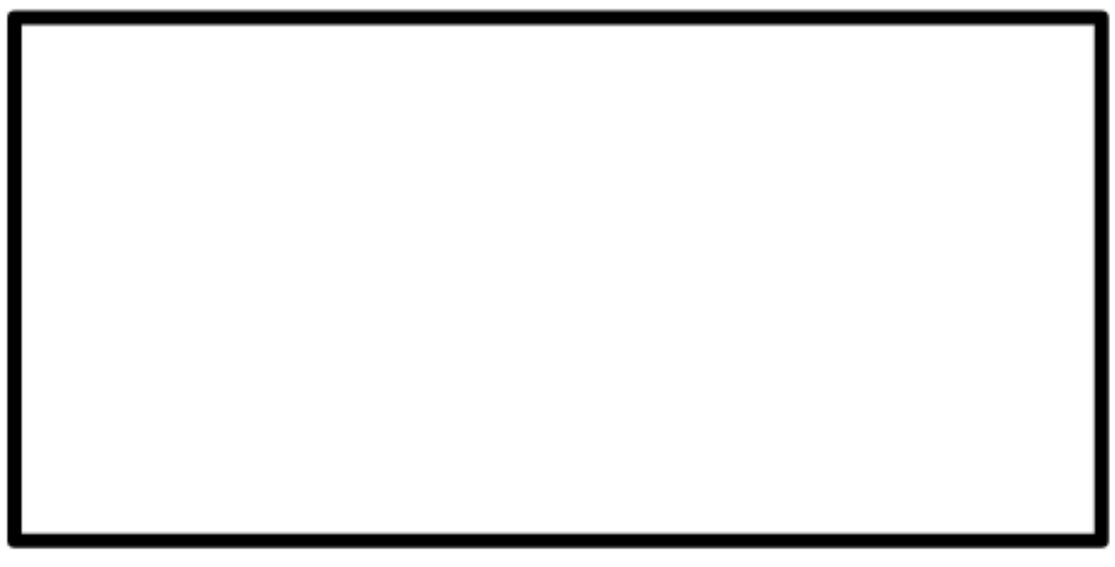

RECTANGLE

---

4)

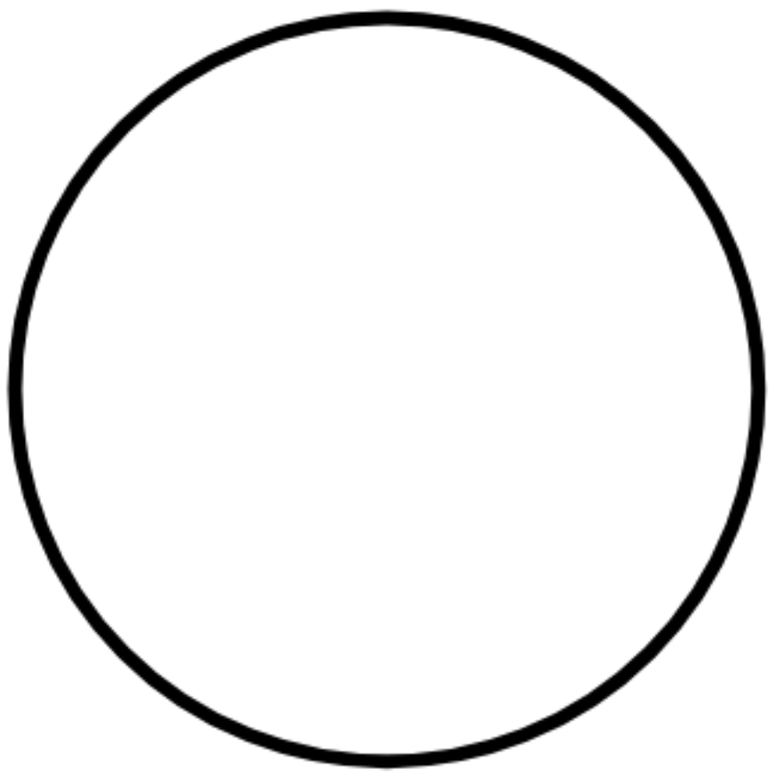

CIRCLE
